Name:_____ Date: _____

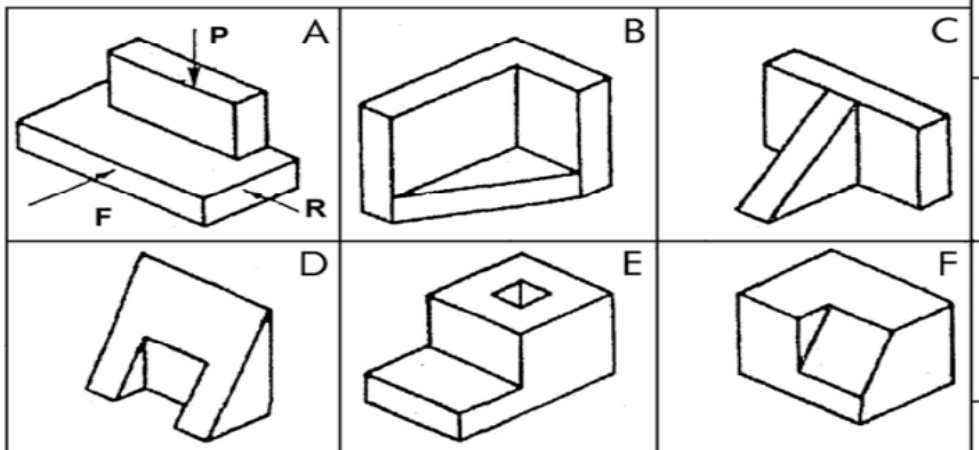

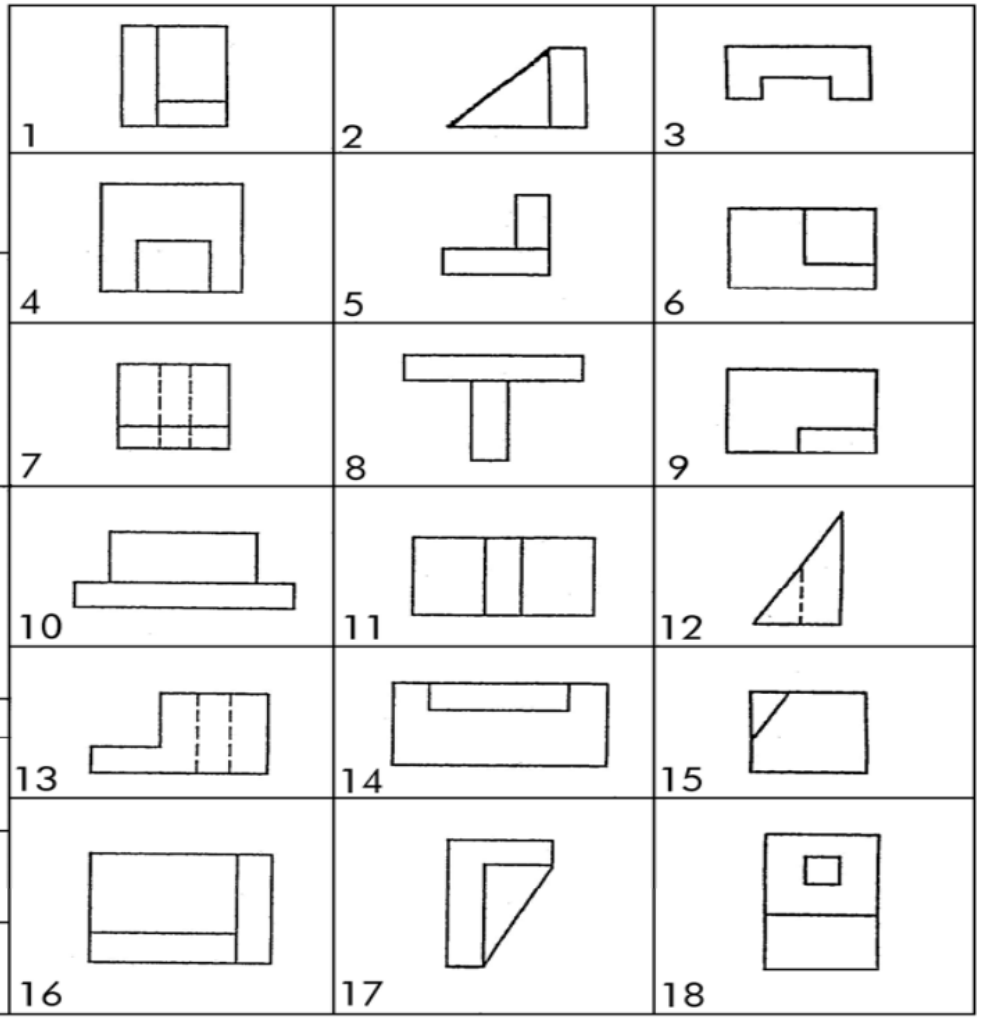

U.02e. Match the orthographic on the right with the isometric on the left, as in A10.

DRAWING	A	B	C	D	E	F
FRONT view in direction of F	10					
PLAN view in direction of P						
SIDE view in direction of R						